Book Title	DDS Number
City Lights	810.064
Dawn Breaks	810.13
Laughing clowns	810.019
Strawberry Fields	810.031
Winter Palace	810.125

If the books were arranged on a shelf with the lowest number to the left, which of the books would appear farthest to the left?

A. City Lights
B. Dawn Breaks
C. Laughing Clowns
D. Strawberry Fields
E. Winter Palace
Correct Answer: C

QUESTION 150

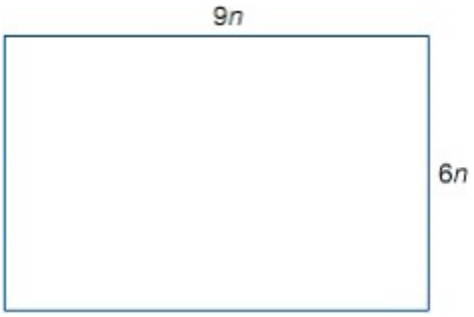

The dimensions of the rectangle shown at the left are represented by 9n and 6n.

Which of the following represents the PERIMETER of the rectangle?

A. 15n
B. 30n
C. 30
D. 9n 2
E. 54n 2

Correct Answer: B

QUESTION 151

Estelle receives a commission of 5% on her sales up to $10,000 and 8% for sales in excess of that amount. In one week, she had sales that totaled $12,000. Which of the following expressions shows the number of dollars Estelle earned in commissions during that week?

A. 0.05 × 12,000
B. 0.08 × 12,000
C. 0.13 × 12,000
D. (0.05 × 2,000) + (0.08 × 10,000)
E. (0.05 × 10,000) + (0.08 × 2,000)

Correct Answer: E

QUESTION 152
Of the 4000 votes cast in a recent election, 8% were incorrectly marked and could not be counted. How many of the votes were CORRECTLY marked?

A. 320
B. 360
C. 3640
D. 3680
E. 3992

Correct Answer: D
QUESTION 153

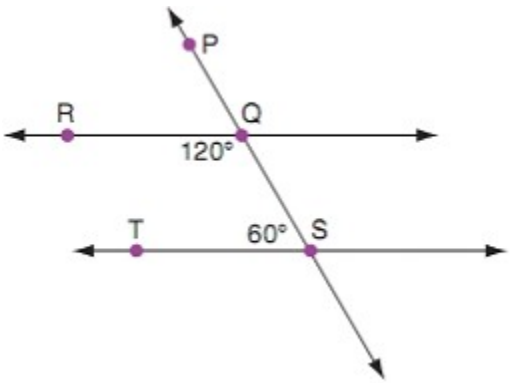

In the figure at the left, parallel lines RQ and TS are intersected by a third line.

What is the measure of angle PQR?

A. 30°
B. 60°
C. 80°
D. 100°
E. 120°

Correct Answer: B

QUESTION 154

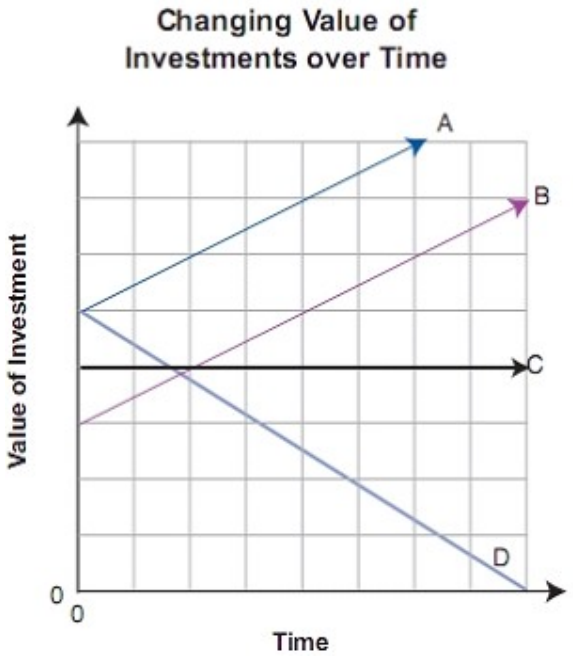

Which investment lost money?

The values of several investments over time are shown in the graph below.

A. A
B. B
C. C
D. D
E. Not enough information is given.

Correct Answer: D

QUESTION 155

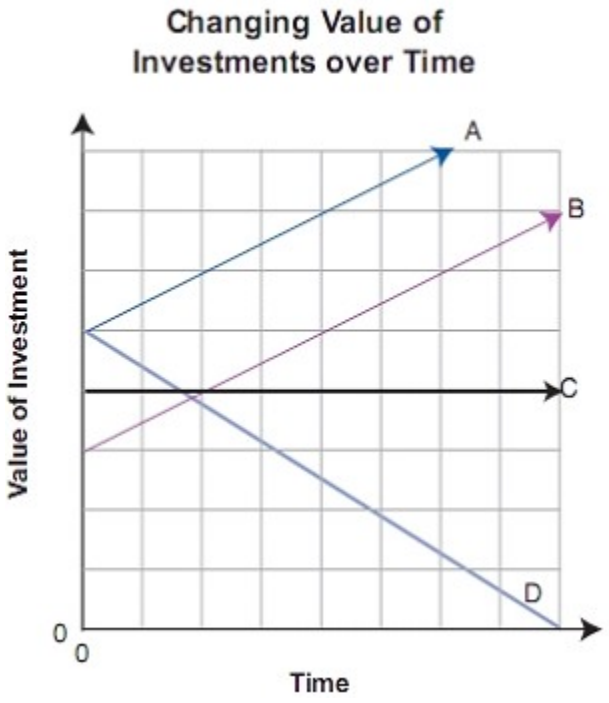

Which investment showed the least change in value?

The values of several investments over time are shown in the graph below.

A. A
B. B
C. C
D. D
E. Not enough information is given.

Correct Answer: C

QUESTION 156

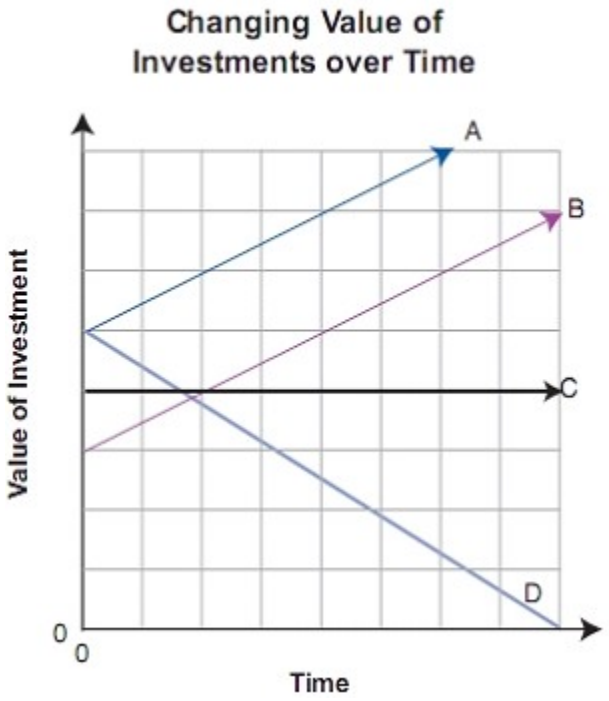

The values of which two investments changed at the same rate?

The values of several investments over time are shown in the graph below.

A. A and B
B. A and D
C. B and C
D. B and D
E. C and D

Correct Answer: A

QUESTION 157
For which two investments was the same amount of money initially invested?